Solving Linear Equations - Level 7-8

Linear equations are written with one unknown variable which is shown by a letter.
It is necessary to **rearrange** the equation in order to find the value of x.

Keywords:
- Linear
- Solve
- Unknown

1. Solve 2x+3 = 7 for the unknown.

   Start by looking at the section of the equation that contains the unknown. In this case the left hand side.

$$2x + 3 = 7 \xrightarrow{-3} 2x = 4 \xrightarrow{-3}$$

   The next step is to collect all constants (numbers) on the side of the equation that does not contain the unknown. We want to move the 3 to the right hand side. Because it is +3, to move it to the other side we must -3.

   We can see that there are still numbers on the right hand side with the unknown. The coefficient (multiplier) of x is 2. Since the 2 is times x we need to divide by 2 to get the x by itself.

$$2x = 4 \xrightarrow{\div 2} x = 2 \xrightarrow{\div 2}$$

   We can see that there are no more numbers on the side of x so the solution is: $x = 2$

   To check the solution, put the unknown back into the original equation. $2 \times 2 + 3 = 7$

Key things to remember:
- Collect all **terms** involving the **unknown** to one side of the equation.
- The opposite of addition is subtraction.
- The opposite of multiplication is division.
- If you do something to one side of the equation you MUST do the same thing to the other side.

Higher Level Questions

A harder question is shown below, the steps taken are shown on the arrows. The first step is to bring all **unknowns** to the same side of the equation.

2. Find the value of x: $6x - 12 = x + 8$

$$6x - 12 = x + 8 \xrightarrow{-x} 5x - 12 = 8 \xrightarrow{+12} 5x = 20 \xrightarrow{\div 5} x = 4 \xrightarrow{\div 5} 5x = 20 \xrightarrow{+12} 5x - 12 = 8 \xrightarrow{-x} 6x - 12 = x + 8$$

Check:

On the left hand side of the **original** equation:
$6(4) - 12 = 24 - 12 = 12$

On the right hand side of the **original** equation:
$4 + 8 = 12$

The left hand side and right hand side of the equation are equal so you know that your solution is correct: $x = 4$

Practice Questions

1. Find the value of x: $6 + 2x = x - 6$

$$
\begin{tikzcd}
6 + 2x = x - 6 \arrow[d, bend right, "-x"'] \arrow[d, bend left, "-x"] \\
\boxed{6 + x} = -6 \arrow[d, bend right, "-6"'] \arrow[d, bend left, "\boxed{-6}"] \\
\boxed{x} = \boxed{-12}
\end{tikzcd}
$$

Check:

$6 + \boxed{2}x = 6 + 2 \times -12 = \boxed{-18}$
$\boxed{x} - 6 = \boxed{-12} - 6 = \boxed{-18}$

Solving Linear Equations

1. Find the value of x: $6x + 13 = 4 + 9x$ (3)

$$6x + 13 = 4 + 9x$$
$$-6x \qquad\qquad -6x$$
$$\boxed{13} = 4 + 3x$$
$$-4 \qquad\qquad -4$$
$$\boxed{9} = \boxed{3x}$$
$$\boxed{\div 3} \qquad\qquad \boxed{\div 3}$$
$$\boxed{x} = \boxed{3}$$

TIP:
When you have unknowns on both sides of the equations you can choose which one to move.
Try and move the lower number of unknowns to avoid negatives.

Check:

$6\boxed{x} + 13 = 6\boxed{3} + 13 = 31$

$4 + 9\boxed{x} = 4 + \boxed{27} = 31$

2. Find the value of x: $7x + 8 = 2x - 2$ (3)

$$7x + 8 = 2x - 2$$
$$-2x \qquad\qquad -2x$$
$$5x + 8 = \boxed{-2}$$
$$\boxed{-8} \qquad\qquad \boxed{-8}$$
$$\boxed{5x} = \boxed{-10}$$
$$\div\boxed{5} \qquad\qquad \div\boxed{5}$$
$$\boxed{x} = \boxed{-2}$$

Check:

$7\boxed{x} + 8 = \boxed{-14} + 8 = \boxed{-4}$

$2\boxed{x} - 2 = \boxed{-6} - 2 = \boxed{-4}$

3. Susie clears out boxes on the weekend. She gets paid £10 for the weekend and an extra £2 for each box she clears. If Susie is paid £40, how many boxes did she clear? (3)

$$\boxed{10 + 2x} = 40$$

$$-\boxed{10} \qquad\qquad -\boxed{10}$$

$$\boxed{2x} = \boxed{30}$$

$$\div\boxed{2} \qquad\qquad \div\boxed{2}$$

$$\boxed{x} = \boxed{15}$$

LOOK!:
This question is asking you to make the linear equation yourself.
HINT:
What is the unknown?

Check:

$$\boxed{2}\boxed{x} + \boxed{10} = \boxed{30} + \boxed{10} = \boxed{40}$$

4. Rearrange to find the unknown:
$3z - 18 = 7z - 10$ (3)

$$3z - 18 = 7z - 10$$

$$\boxed{+18} \qquad\qquad \boxed{+18}$$

$$\boxed{3z} = \boxed{7z + 8}$$

$$\boxed{-7z} \qquad\qquad \boxed{-7z}$$

$$\boxed{-4z} = \boxed{8}$$

$$\boxed{\div -2} \qquad\qquad \boxed{\div -2}$$

$$\boxed{z} = \boxed{-2}$$

NOTE:
This question uses z as the unknown. Any letter may be used as the unknown.

Check:

$$3\boxed{z} - 18 = \boxed{-6} - 18 = \boxed{-24}$$
$$7\boxed{z} - 10 = \boxed{-14} - 10 = \boxed{-24}$$